Supply and Demand Practice

Name: _____ **Date:** _____

Directions: Read through each of the following examples. Use the graph to show the impact on demand or supply by shifting the appropriate curve. Use an arrow to show the change in price and quantity. Write a brief reason for your answer. Once completing those steps on your own, compare your answers with your team member(s).

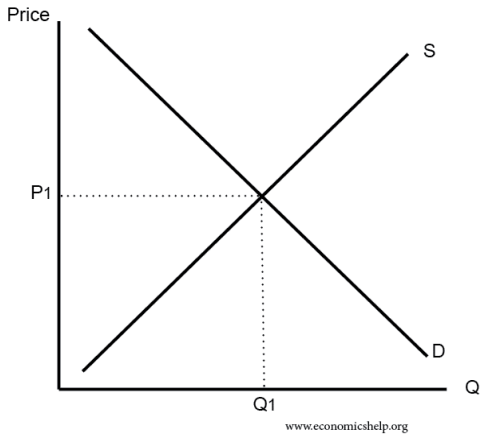	Ms. Supply and Mr. Demand are excited to select products for their gift registry. They were expecting to register at Econo-Home. However, three additional home retailers have opened in their town. What will happen in the market for home retailers? P Q Reason:
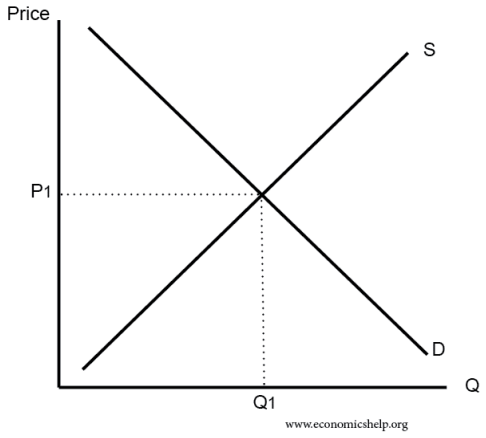	As Ms. Supply begins to search for the perfect wedding dress, the economy enters an economic downturn. What will happen in the market for designer wedding dresses that have a good substitute? P Q Reason:

Copyright © Council for Economic Education

Ms Supply and Mr Demand

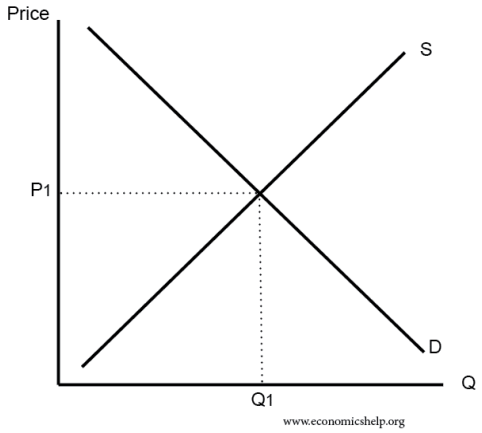	Ms. Supply and Mr. Demand's wedding is the party of the year. Friends and family are arriving from out of town for the big day. What happens to the demand for hotel rooms? P Q Reason:
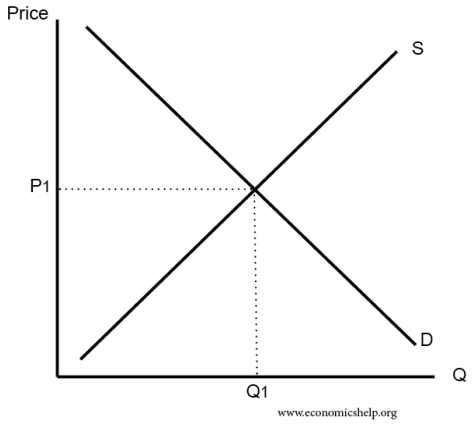	Econo Florist raises its prices on all floral arrangements. What happens to the demand for wedding centerpieces? P Q Reason:
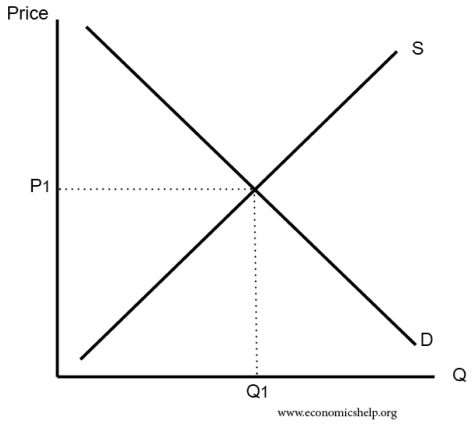	There is a new state-of-the-art technology used to produce wedding selfie photo stations, making them cheaper and faster. What happens to the supply for wedding selfie stations? P Q Reason:

Copyright © Council for Economic Education

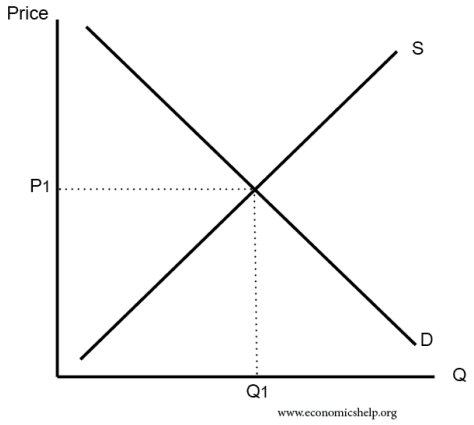	The price of satin, which is the primary fabric used to make wedding dresses, increases. What happens to the supply of wedding dresses? P Q Reason:
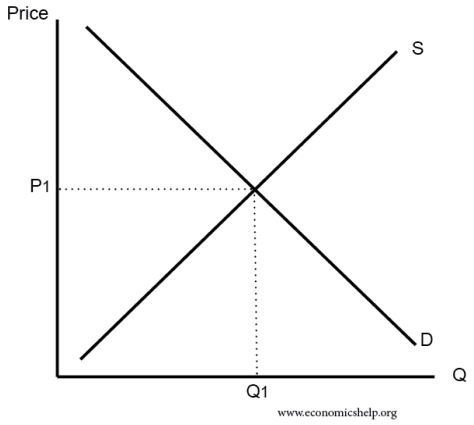	The price of hiring a DJ, a substitute for a band at weddings, increases. What happens to the demand curve for bands this year? P Q Reason:
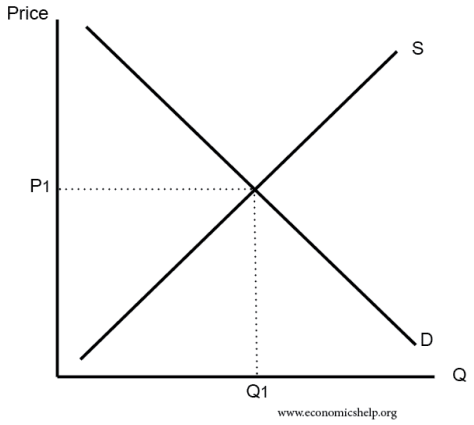	According to TikTok influencer, Econo-Wedding, there are 2.2 million newly engaged couples planning a wedding this year. What happens to the demand curve for weddings this year? P Q Reason:

Copyright © Council for Economic Education

Ms Supply and Mr Demand

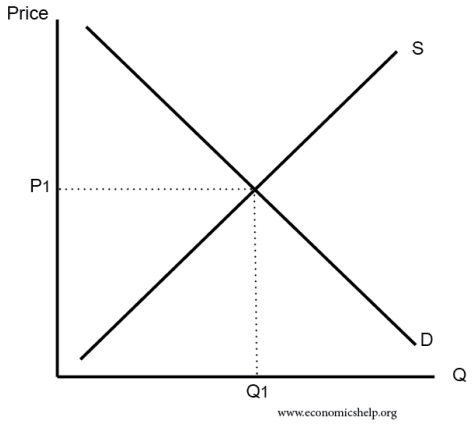	Mr. Demand surprises his bride with a honeymoon to climb Mt. Kilimanjaro. Adventure honeymoons are all the rage this year. What happens to the demand for adventure honeymoons? P Q Reason:
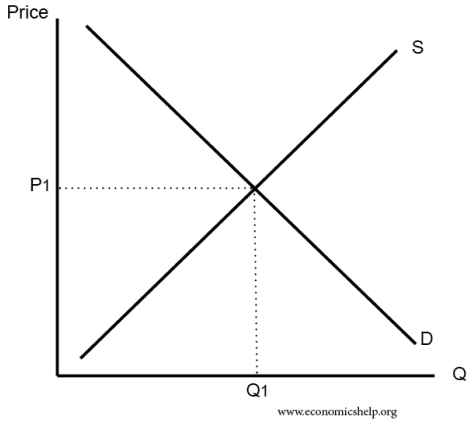	One of the top three catering hall franchises Weddings R US, goes out of business. What happens to the supply of catering halls? P Q Reason:
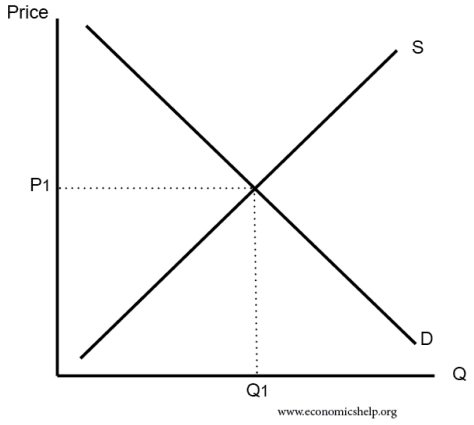	Ms. Supply receives a promotion with a pay increase. She decides to purchase her wedding favors instead of making them herself. What happens to the demand for purchased wedding favors? P Q Reason:

Copyright © Council for Economic Education

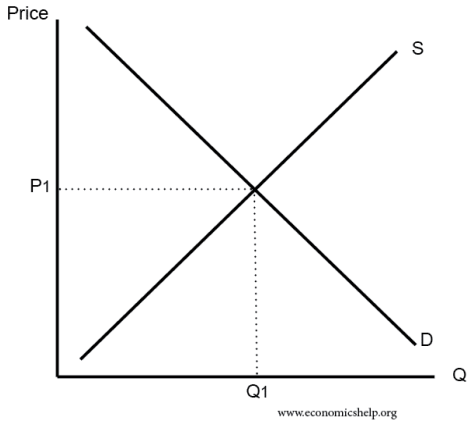	At the bridal shower, Mr. Demand and Ms. Supply do not receive a coffee-maker due to a shortage of factory parts. What happened in the marketplace to the supply of coffee makers? P Q Reason:

Copyright © Council for Economic Education